Easykids.in

Date _____

Count, Cross and Write

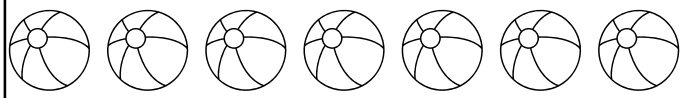

7 - 5 = ◯

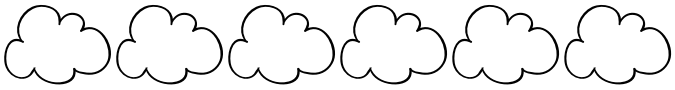

6 - 5 = ◯

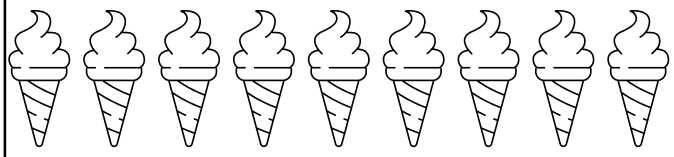

9 - 5 = ◯

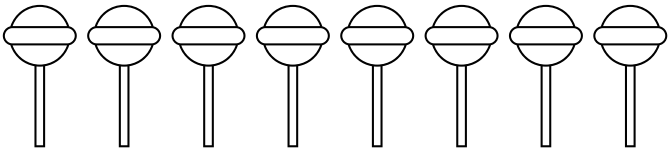

8 - 6 = ◯

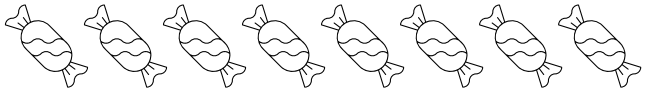

8 - 6 = ◯

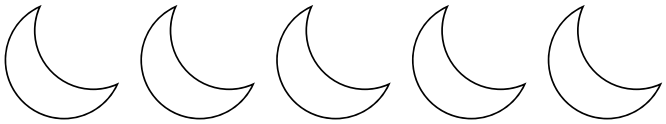

5 - 4 = ◯

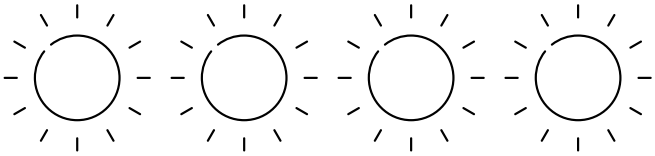

4 - 2 = ◯

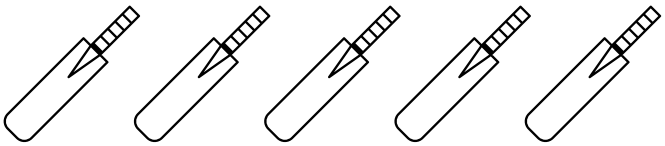

5 - 4 = ◯

Discover a wide range of educational worksheets available at www.easykids.in
Copyright © 2023 - Easykids.in - All rights reserved